Machu Picchu Math

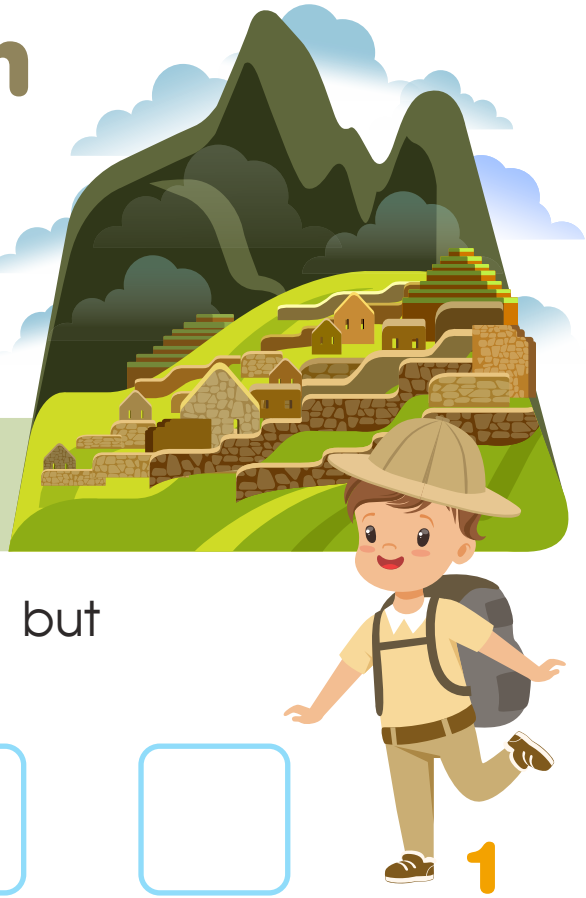

James and his family take a trip to Peru to explore Machu Picchu. How much of Machu Picchu does James explore each day?

Check the correct point on the number lines to represent each fraction.

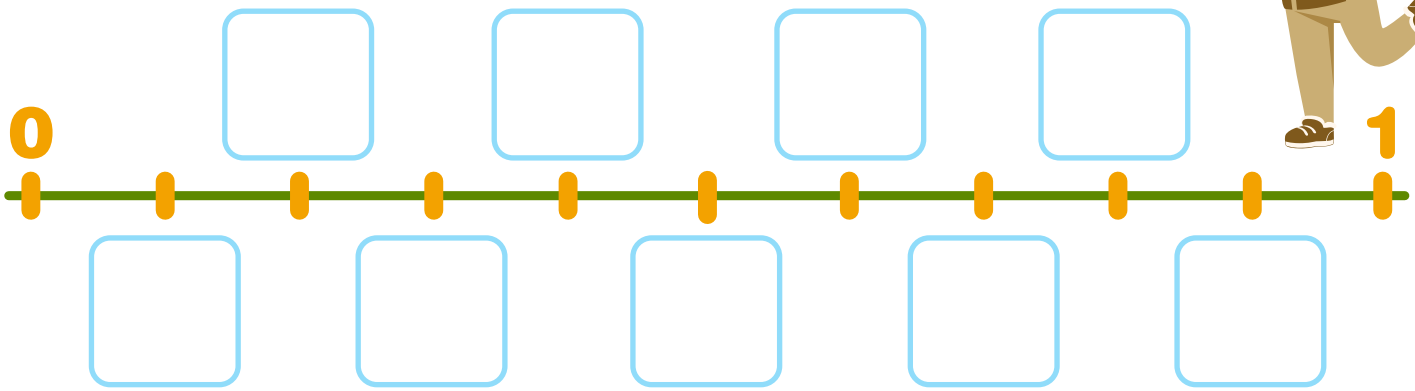

On the first day, he has a late start but explores **5/10** of Machu Picchu.

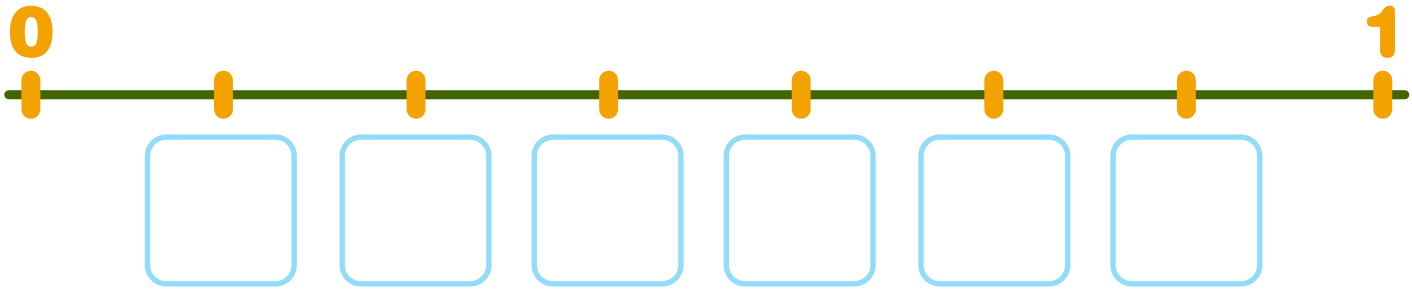

On the second day, he gets up early and hikes all day. He has now explored **5/7** of Machu Picchu.

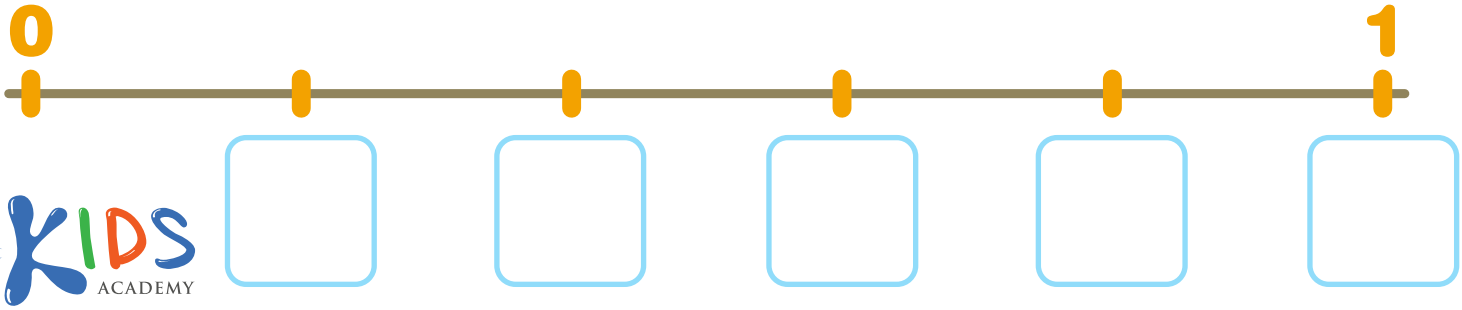

On the third day, he wants to make sure he sees as much as possible. He has now explored **5/5** of Machu Picchu!

Copyright © 2018 Kids Academy Company. All rights reserved

Get more worksheets at www.kidsacademy.mobi

Machu Picchu Math Worksheet

Worksheet Answer Key.

Scan the QR code to get the answer key for this worksheet. In it, you'll also find an explanation of how to solve the worksheet and additional learning resources.

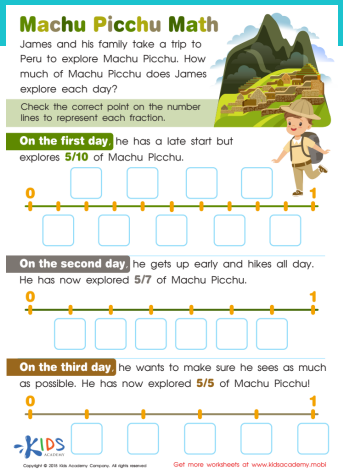

Complete this worksheet online.

Scan the QR code below to open this interactive worksheet!

Let your child learn and play! The worksheet comes with a professional voice over of the task, and will be automatically checked and scored upon completion. Your child will also get suggestions of similar activities.

You can open this online worksheet in any browser and on any device. NO registration or app installation is needed to start learning. Just scan the QR code and there you are!

Ready to learn more? Use the code below to access a free lesson!

Interactive games, educational videos, online quizzes and our full worksheet collection – check it all out now!

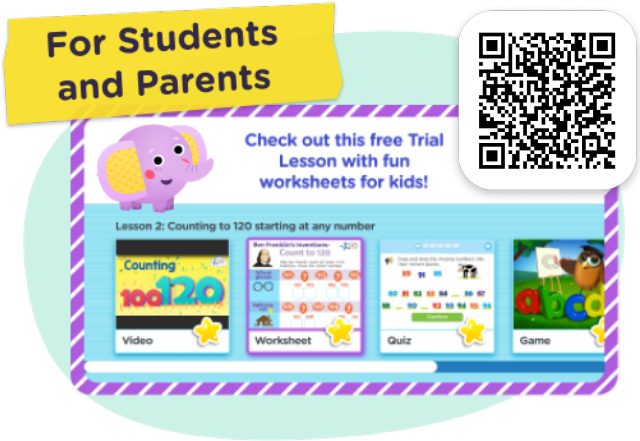

https://www.kidsacademy.com/tg/

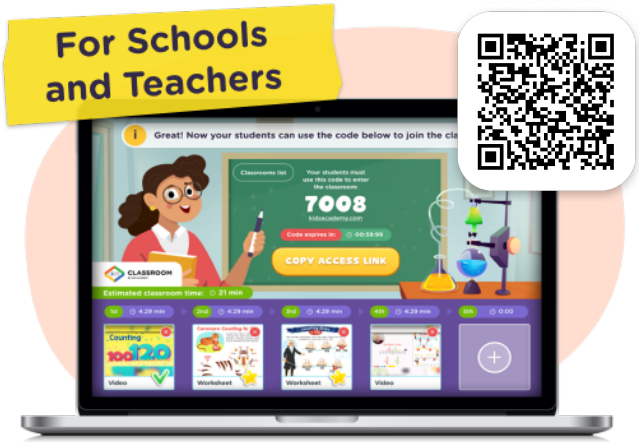

https://www.kidsacademy.com/classroom/

Copyright © 2024 Kids Academy Company. All rights reserved